Multiplication sentences

Grade 2 Multiplication Worksheet

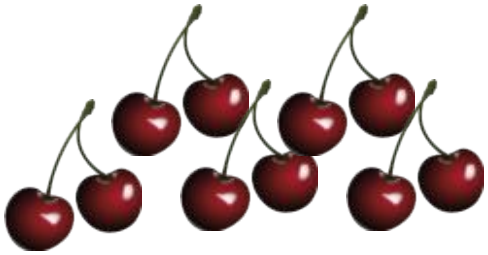

Circle the equation that describes the group of objects.

5 x 4 = 5 x 2 =

3 x 2 = 4 x 2 =

How many cherries are there? _____

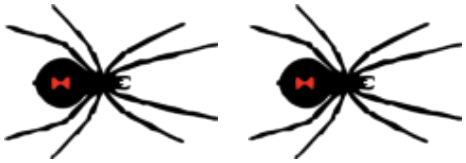

2 x 4 = 2 x 8 =

2 x 6 = 4 x 8 =

How many spider legs are there? _____

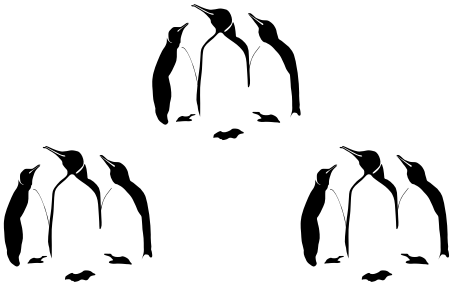

9 x 3 = 6 x 3 =

3 x 9 = 3 x 3 =

How many penguins are there? _____

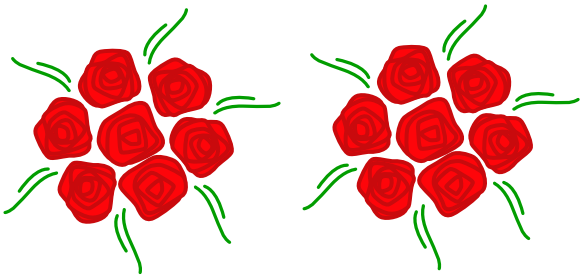

5 x 7 = 4 x 2 =

2 x 7 = 2 x 5 =

How many roses are there? _____

Multiplication sentences

Grade 2 Multiplication Worksheet

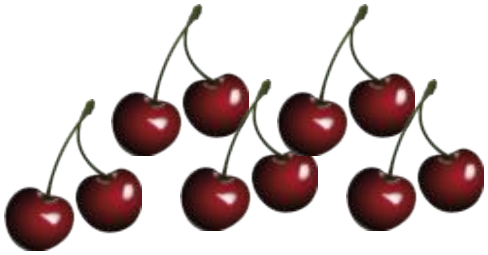

Circle the equation that describes the group of objects.

5 x 4 = 5 x 2 =

3 x 2 = 4 x 2 =

How many cherries are there? 10

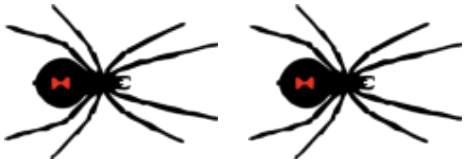

2 x 4 = 2 x 8 =

2 x 6 = 4 x 8 =

How many spider legs are there? 16

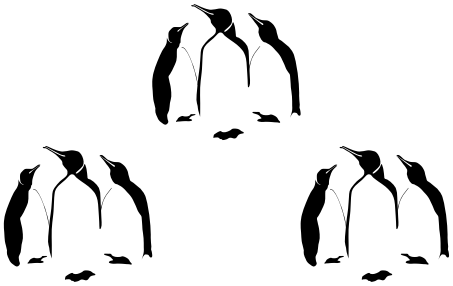

9 x 3 = 6 x 3 =

3 x 9 = 3 x 3 =

How many penguins are there? 9

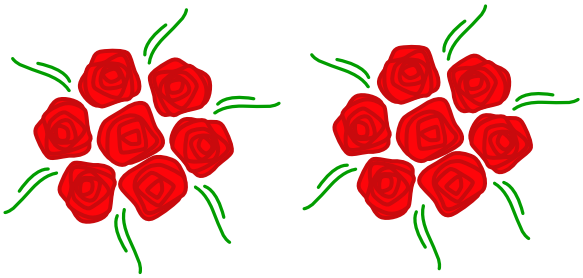

5 x 7 = 4 x 2 =

2 x 7 = 2 x 5 =

How many roses are there? 14